GCSE Mathematics Practice Tests: Set 9

Paper 1H (Non-calculator)

Time: 1 hour 30 minutes

You should have: Ruler graduated in centimetres and millimetres, protractor, pair of compasses, pen, HB pencil, eraser, calculator. Tracing paper may be used.

Instructions

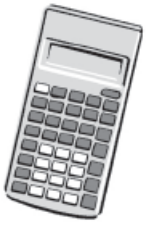

- Use **black** ink or ball-point pen.
- **Fill in the boxes** at the top of this page with your name, centre number and candidate number.
- Answer **all** questions.
- Answer the questions in the spaces provided – *there may be more space than you need*.
- **Calculators may be used.**
- Diagrams are NOT accurately drawn, unless otherwise indicated.
- You must **show all your working out.**

Information

- The total mark for this paper is 80
- The marks for **each** question are shown in brackets – *use this as a guide as to how much time to spend on each question*.

Advice

- Read each question carefully before you start to answer it.
- Keep an eye on the time.
- Try to answer every question.
- Check your answers if you have time at the end.

Answer ALL questions.

Write your answers in the spaces provided.

You must write down all the stages in your working.

1

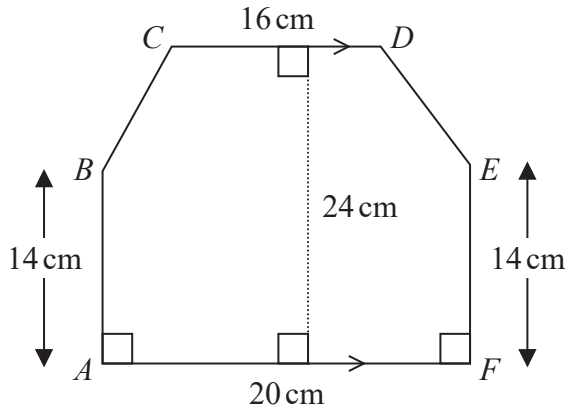

Diagram **NOT** accurately drawn

Here is a hexagon *ABCDEF*.

CD is parallel to *AF*.

Work out the area of hexagon *ABCDEF*.

..... cm^2

(Total for Question 1 is 4 marks)

2

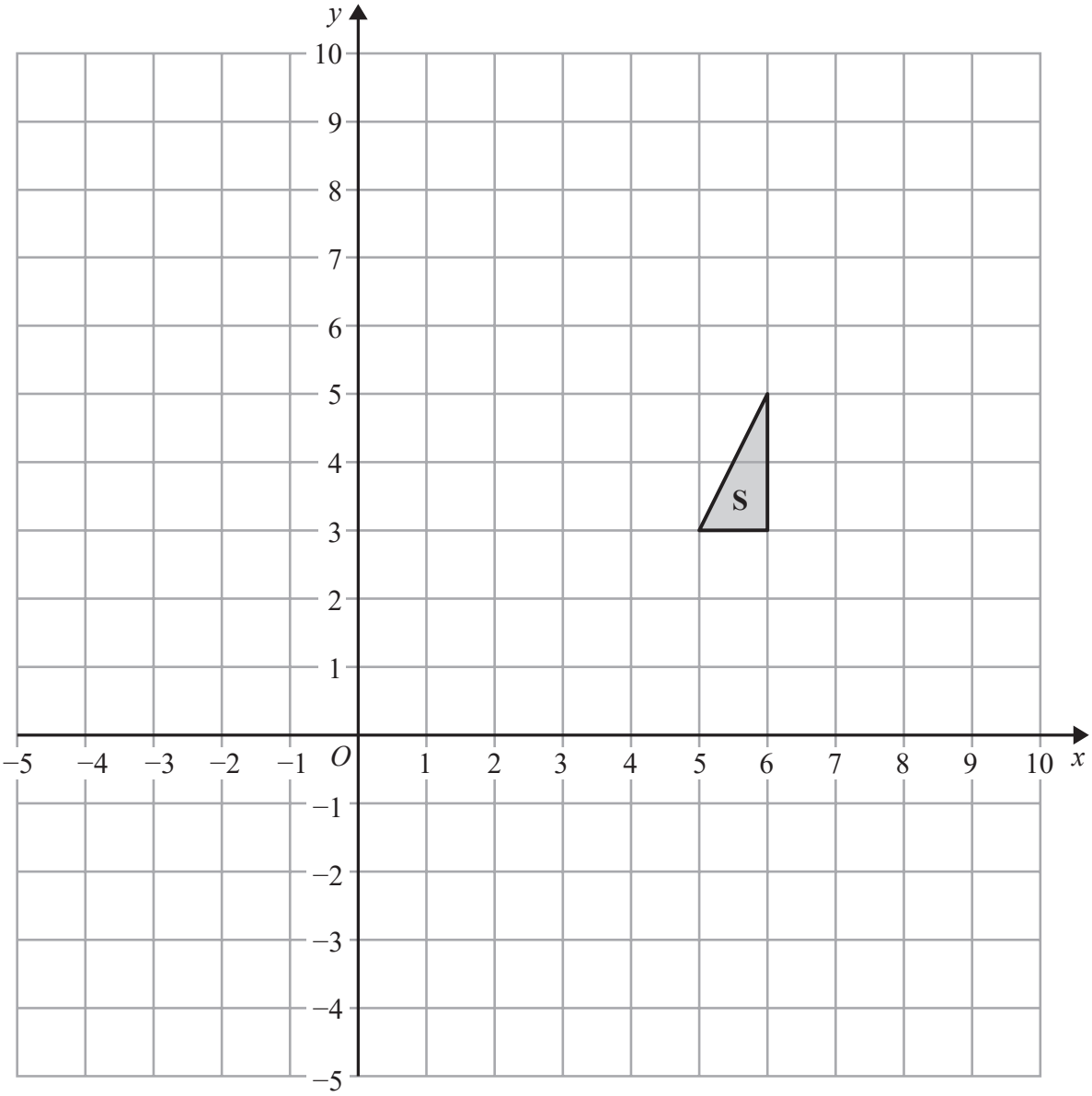

(*a*) Reflect triangle **S** in the line $y = x$
Label the new triangle **R**.

(2)

(*b*) Translate triangle **S** by the vector $\begin{pmatrix} -4 \\ -6 \end{pmatrix}$

Label the new triangle **T**.

(1)

(Total for Question 2 is 3 marks)

3 $E = n^2 + n + 5$

Ali thinks that the value of E will be a prime number for any whole number value of n.

Is Ali correct?

You must give a reason for your answer.

.....

.....

(Total for Question 3 is 2 marks)

4

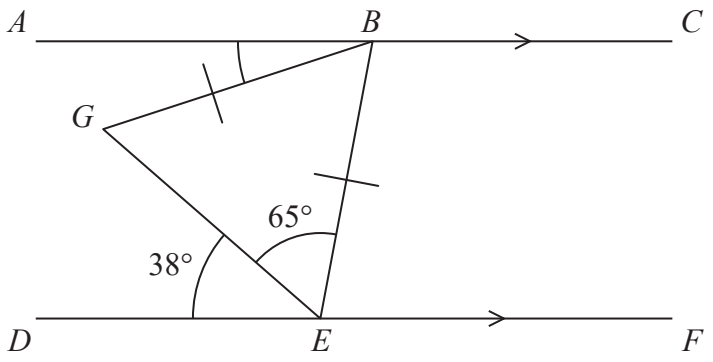

Diagram **NOT** accurately drawn

ABC and *DEF* are parallel lines.

BG = *BE*
Angle *DEG* = 38°
Angle *GEB* = 65°

Find the size of angle *ABG*.

..... °

(**Total for Question 4 is 3 marks**)

5 Here are the first four terms of an arithmetic sequence.

6 10 14 18

(*a*) Find an expression, in terms of n, for the nth term of this sequence.

.....

(2)

(*b*) Write down an expression, in terms of n, for the $(n + 1)$th term of this sequence.

.....

(1)

(Total for Question 5 is 3 marks)

---

6 (*a*) Simplify fully $\dfrac{20x^2y^6}{4x^2y^2}$

.....

(2)

(*b*) Make e the subject of the formula $h = 3e + f$

.....

(2)

(Total for Question 6 is 4 marks)

---

7 (*a*) Write 1 390 000 in standard form.

.....

(1)

(*b*) Write 0.005 in standard form.

.....

(1)

(Total for Question 7 is 2 marks)

8 Solve

$$3x + 2y = 15$$
$$10x - 4y = 2$$

Show clear algebraic working.

x = ...

y = ...

(**Total for Question 8 is 3 marks**)

9

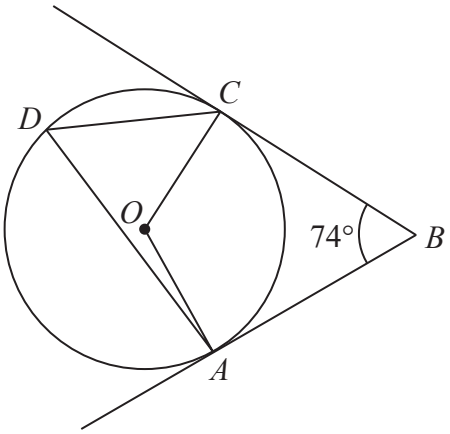

Diagram **NOT** accurately drawn

A, *C* and *D* are points on a circle, centre *O*.
AB and *CB* are tangents to the circle.

Angle *ABC* = 74°

Work out the size of angle *ADC*.
Show your working clearly.

.....°

(**Total for Question 9 is 3 marks**)

10 Each month Edna spends all her income on rent, on travel and on other living expenses.

She spends $\frac{1}{3}$ of her income on rent.

She spends $\frac{1}{5}$ of her income on travel.

She spends \$420 of her income on other living expenses.

Work out her income each month.

\$.....

(**Total for Question 10 is 4 marks**)

11 $128 = 4^{2x} \times 2^{x}$

Work out the value of x.

x = ...

(Total for Question 11 is 3 marks)

12 (*a*) Simplify $(2e^2 f^3)^3$

.....
(2)

(*b*) Expand and simplify $(3x - 4y)(x + 3y)$

.....
(2)

$\dfrac{\sqrt{a} \times a}{a^{-2}}$ can be written in the form a^k

(*c*) Find the value of k.

$k =$ .....
(2)

(*d*) Simplify $\dfrac{2^n - 1}{4^n - 1}$

.....
(2)

(Total for Question 12 is 8 marks)

13 There are two bags of counters, bag **X** and bag **Y**.

There are 20 counters in bag **X**.
11 of the counters are blue and the rest are red.

There are 16 counters in bag **Y**.
9 of the counters are blue and the rest are red.

Arkady takes at random a counter from bag **X** and takes at random a counter from bag **Y**.

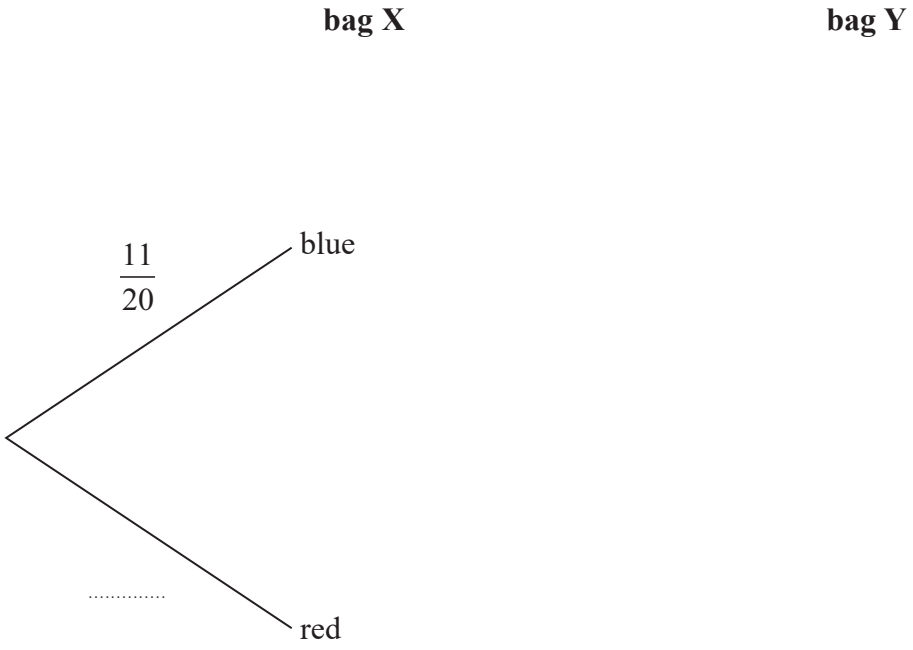

(*a*) Complete the probability tree diagram.

(3)

(*b*) Work out the probability that the two counters are both red.

.....
(2)

(*c*) Work out the probability that the two counters are both red or are both blue.

.....
(3)

(Total for Question 13 is 8 marks)

---

14 The table gives information about the areas, in hectares, of some farms in Spain.

Area (A hectares)	**Frequency**
$0 < A \leq 20$	40
$20 < A \leq 50$	90
$50 < A \leq 100$	140
$100 < A \leq 300$	140
$300 < A \leq 350$	40

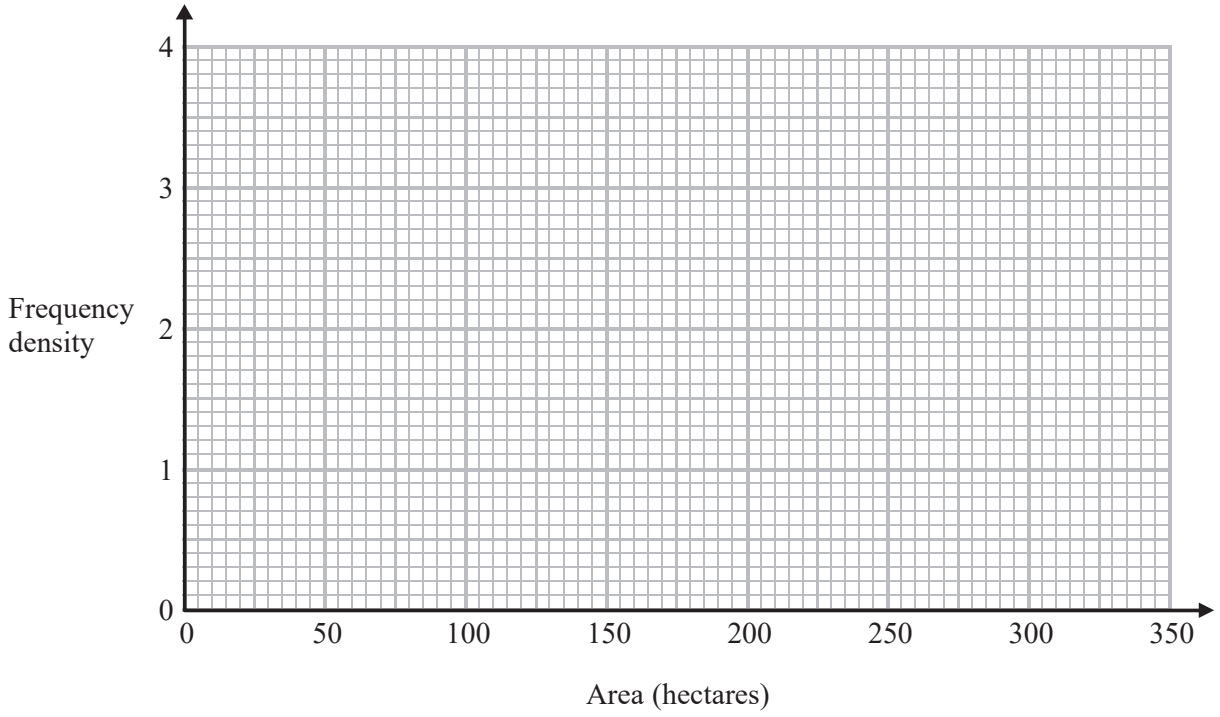

On the grid, draw a histogram for this information.

(Total for Question 14 is 3 marks)

15 (*a*) Use algebra to show that $0.4\dot{3}\dot{6} = \frac{24}{55}$

(2)

(*b*) Show that $\frac{\sqrt{20}+\sqrt{80}}{\sqrt{3}}$ can be expressed in the form $\sqrt{a}$ where a is an integer.

Show your working clearly.

(3)

(Total for Question 15 is 5 marks)

16 Two functions, f and g are defined as

$$\text{f} : x \mapsto 1 + \frac{1}{x} \qquad \text{for } x > 0$$

$$\text{g} : x \mapsto \frac{x+1}{2} \qquad \text{for } x > 0$$

Given that h = fg

express the inverse function h^{-1} in the form $\text{h}^{-1} : x \mapsto \ldots$

$\text{h}^{-1} : x \mapsto$ .....

(Total for Question 16 is 4 marks)

17

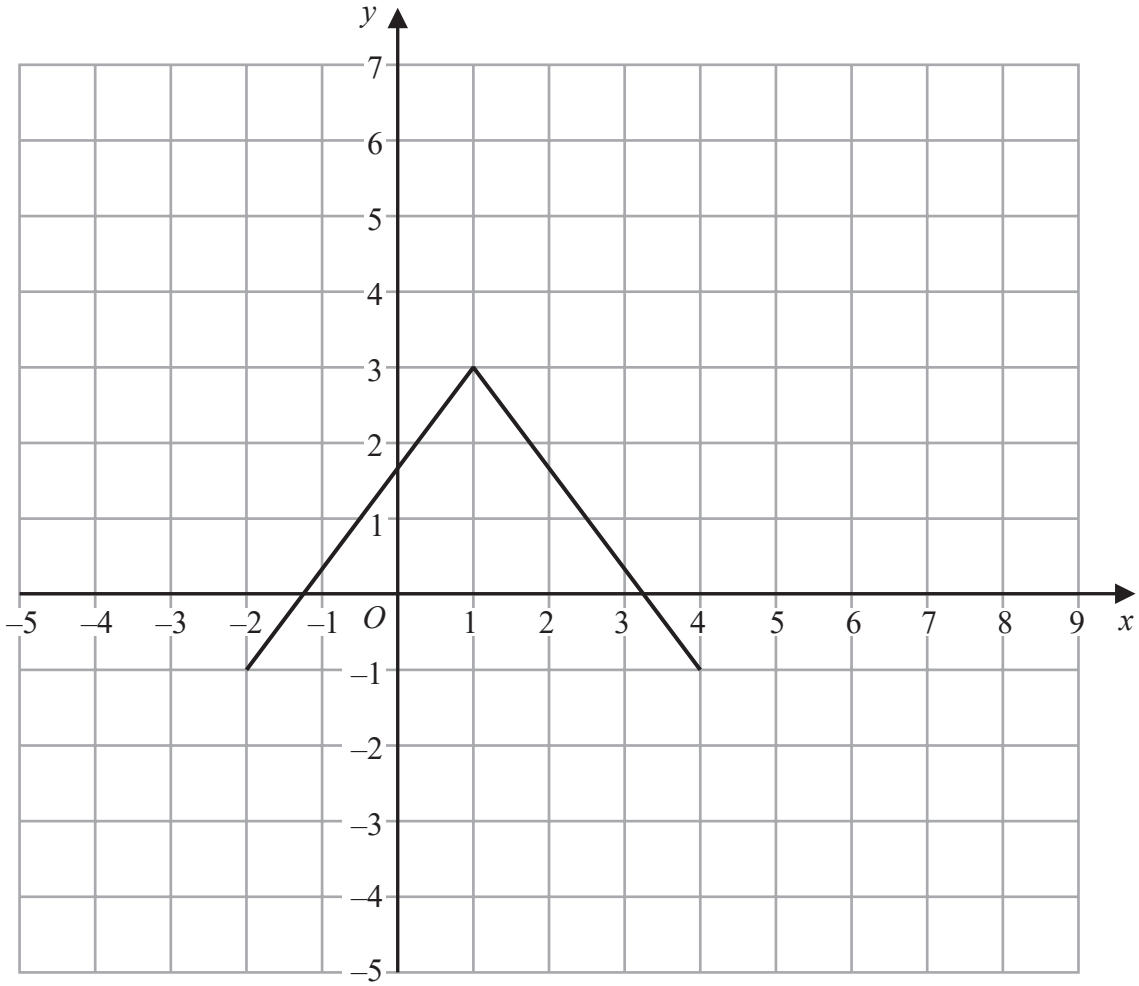

Here is the graph of $y = \mathrm{f}(x)$

(*a*) On the grid above, draw the graph of $y = 2 + \mathrm{f}(x)$

(2)

Here is the graph of $y = \mathrm{f}(x)$

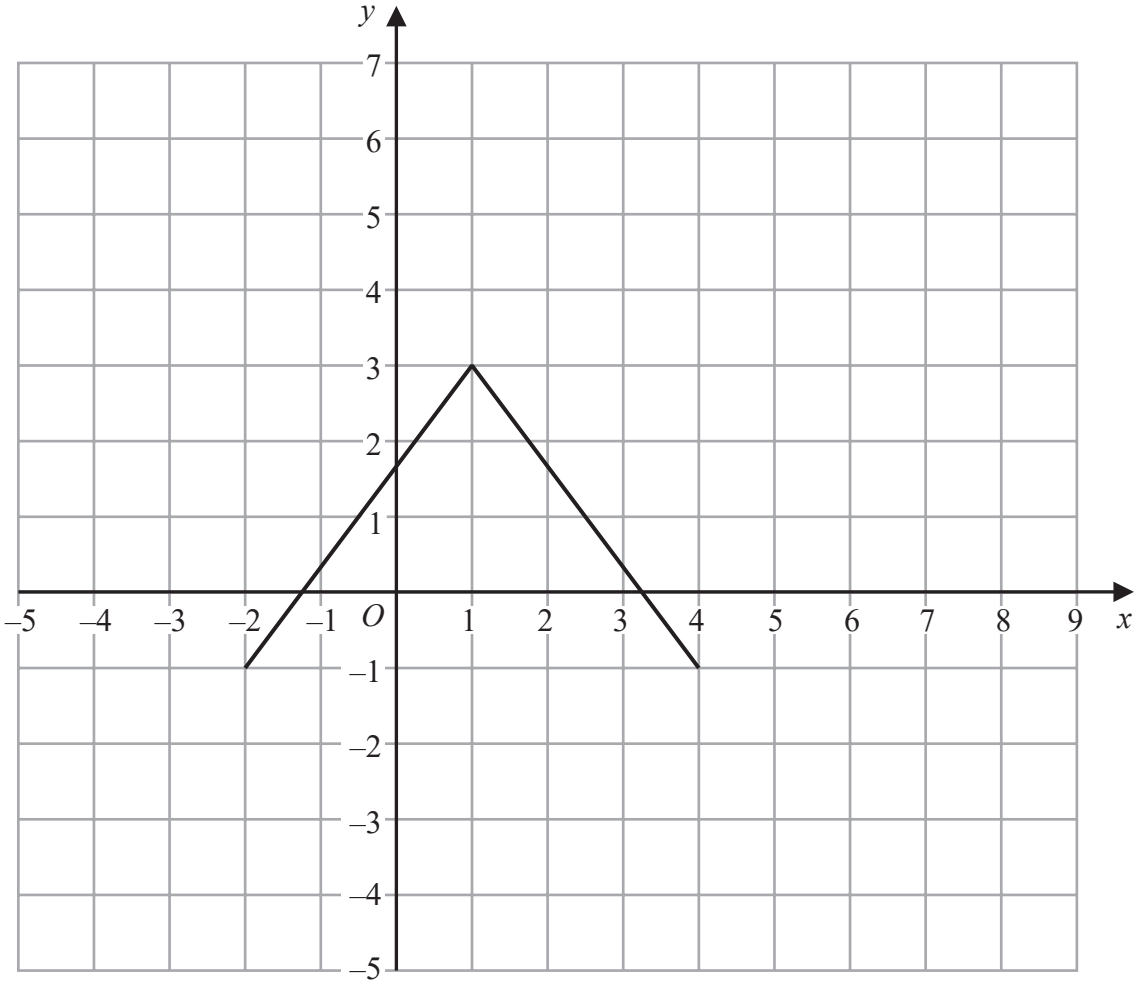

(*b*) On the grid above, draw the graph of $y = \mathrm{f}(-x)$

(2)

(Total for Question 17 is 4 marks)

18 (*a*) Show that $x(x - 1)(x + 1) = x^3 - x$

(1)

(*b*) Prove that the difference between a whole number and the cube of this number is always a multiple of 6.

(3)

(Total for Question 18 is 4 marks)

[This question wouldn't appear on a GCSE (9-1) paper but it's been left in as a challenge problem to solve!]

19 Work out the sum of the multiples of 3 between 1 and 1000.

.....

(Total for Question 19 is 4 marks)

TOTAL FOR PAPER IS 80 MARKS

BLANK PAGE